Plot 48 Muwayire Rd (behind IHK Hospital)
P.O.BOX 5337, Kampala - Uganda
Tel: 256783111908
Email: info@stagnes.co.ug
Website: www.stagnes.co.ug

FRIDAY, JANUARY 29TH, 2021
PRIMARY FIVE MATHEMATICS WEEKEND HOMEWORK

1. Add: 5 2 7 + 3 3 3

2.

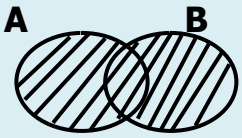

Describe the shaded region.

3. Write **2,076** in words.

4.

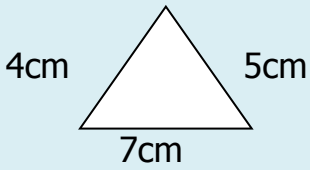

Workout the **total distance** round the figure below.

5. Find the next number in the sequence.

   30, 25, 20, _____

6. One packet of salt costs **Shs. 800**. Find the cost of **3** similar packets.

7. What is $\frac{1}{4}$ of **12**?

8. Write as multiplication.

4 + 4 + 4 = _____ **x** _____

9. Round off **387** to the nearest hundreds.

10. **Shade** $\frac{1}{3}$

11. **Add:**

	Wks	**Days**
	3	5
+	1	3

_____

12. How many $\frac{1}{2}$ litre cups can fill a **five litre** jerrycan?

13. Express **55** in Roman Numerals.

14. In the space below, draw a right angled triangle.

15. Find the complement of $\mathbf{70^0}$.

END