Plot 48 Muwayire Rd (behind IHK Hospital)
P.O.BOX 5337, Kampala - Uganda
Tel: 256783111908
Email: info@stagnes.co.ug
Website: www.stagnes.co.ug

PRIMARY FIVE MATHEMATICS WEEKEND HOME WORK
FRIDAY, OCTOBER 30TH, 2020

NAME: _____

1. Write 33 in Roman numerals.

2. Shade $\frac{2}{5}$ in the figure below.

3. Expand 3401 using indices of ten.

4. Subtract 19 from 100.

5. A mosquito has 6 legs. How many mosquitoes have 42 legs.

6.

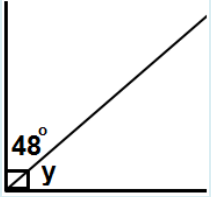

Find the value of angle y in the figure below.

7. What is the place value of 3 in $1342_{\textbf{five}}$?

8. In a class of 40 pupils, $\frac{5}{8}$ of them are girls and the rest are boys.

a) Find the fraction of boys in the class.

b) How many boys are in the class?

9.

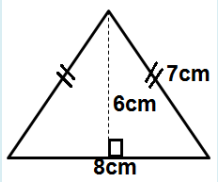

Use the figure below to answer questions that follow.

a) Name the type of triangle above.

b) What is the perimeter of the figure?

***** **END*****