Kabojja Junior School
P. 7 Term I Revision Test 2029 (Set II)
English.
Time allowed: 2 hours and 15 minutes

Name: _____ Stream: _____

SECTION A
Sub-section I (30 marks)

Use the correct form of the words given in brackets to complete the sentences.

1. The _____ of P.7 candidates is always done by the head teacher. (register)
2. The examinations _____ early in spite of the bad weather. (begin)
3. The girls sang _____ than the boys. (happy)
4. The candidates _____ the invigilators with their examination papers. (trust)
5. No one was willing to stand _____ for the convict, so the bail was not granted. (sure)
6. One should do the examinations _____(self)
7. Many _____ come to Uganda for holidays. (Britain)
8. The _____ boys were suspended by the head teacher. (mischief)
9. Either you or _____ will get aggregate 4. (me)
10. The UNEB scout walked _____ in the examination room. (gentle)

In questions 11 – 15, fill in the blank spaces with a suitable word(s).

11. _____ to perform better, you should programme your revision well.
12. At the end of term III, we broke _____ for our holidays.
13. Have you seen the invigilator _____ the UNEB official told us?
14. Our sports day was marred _____ a heavy down pour on Monday.

15. My uncle's duck and its _____ have been taken for vaccination.

In questions 16 and 17, re – arrange the given words to form sensible sentences.

16. examination, invigilated, English, your, was, whom, by?

_____

17. ought to, road, learn, all, the, users, Highway, code

_____

For questions 18 – 20, re- arrange the given words in their English alphabet.

18. computerise, computer, compute, computation

_____

19. cheese, chew, cheetah, chef, cheque

_____

For questions 20 – 22, rewrite giving a single word for the underlined group of words.

20. The guest of honour was given a collection of flowers on arrival at the airport.

_____

21. The people attending a church service listened very carefully to the priest.

_____

In questions 22 – 23, use each of the words to construct a sensible sentence by showing that you know the difference in their meaning.

22. court

_____

_____

23. coat

_____

_____

For questions 24 – 25, write the following abbreviations in full.

24. CD: _____

25. c/o: _____

In questions 26 – 27, rewrite the sentences and replace the underlined words with the correct plurals

26. You ought to include a referee in your application letter.

_____

27. Did you hand in your examination script?

_____

In questions 28 – 30, replace the underlined words with their correct opposite forms.

28. A television is cheaper than a laptop.

_____

29. The mechanic repaired my father's vehicle very carefully.

_____

30. She counted all the numbers in descending order.

_____

Sub - section II

Re – write the following sentences as instructed in brackets.

31. The teacher will allow me to debate if I agree to oppose the motion.
(Rewrite the sentence using "unless")

_____

_____

32. Tom is hardworking. Kenneth is equally hardworking.
(Rewrite the sentence using:… as…..as……)

_____

_____

33. The man was arrested. The man's wife is the village secretary for information.
(Rewrite the sentence using….whose……..)

_____

_____

34. Young children like playing with objects that look like rectangles.
(Rewrite the sentence ending……objects.)

_____

_____

35. It is three years since I last talked to uncle Joseph.
(Rewrite the sentence ending: …ago.)

_____

_____

36. Musoke ate a lot of food. He developed stomach pains.
(Rewrite as one sentence beginning: Having……..)

_____

_____

37. The farmers will plant the crops before the end of the month.
(Rewrite the sentence beginning: By the end…….)

_____

_____

38. It is a long way from Jinja to Masaka. (Rewrite the sentence using…..far……)

_____

_____

39. You are not polite. The waitress is not polite.
(Join into one sentence using 'neither')

_____

40. The candidates assembled outside the main hall immediately the supervisor rang the bell. (Rewrite the sentence using:……hardly……)

_____

_____

41. My mother will make for me a revision timetable.
(Rewrite the sentence using:…going to……..)

_____

_____

42. "Shall we have remedial classes during the holidays?" Joel asked.
(Begin: Joel wanted…….)

_____

_____

43. The UNEB – scout has already arrived at school.
(Rewrite the sentence ending 'yet'.)

_____

_____

44. The carpenter repaired my sofa set after I had paid all the money.
(Rewrite the sentence using:…..until……..)

_____

_____

45. The invigilator slapped Andrew. The invigilator chased Andrew out of the room.
(Join the sentences beginning: Not only…….)

_____

_____

46. Our class teacher requested that I continue with my work.
(Rewrite the sentence using carry instead of the underlined word.)

_____

_____

47. They punished the naughty boys. (Begin: The naughty……)

_____

_____

48. All the boys passed the test except Kabuye.
(Rewrite the sentence beginning: Whereas……..)

_____

_____

49. Robert, lend me two hundred thousand shillings. (Rewrite and begin: May I…….)

_____

_____

50. You acquire more knowledge as you read many books.
(Rewrite the sentence beginning: The……)

_____

_____

SECTION B

51. **Read the passage below and, in full sentences, answer the questions about it**

The first term holiday had ended the day before. On Friday morning, Apio was very happy because he was to travel to the village from where he would rest for a month. He was also happy to see that he was the best in the end of term examination. Apio had the been one of the ten boys Mr. Kaoko, the P.7 classteacher had punished for leaving class without permission.

That morning, Apio travelled by the earliest bus. He reached Abalo village after a two hour journey.

In the first week of the holiday, Apio stayed home helping his father to feed the animals on the farm. Every morning, he would fetch water for the animals and take them to the field for grazing.

In the second week, Apio requested to go and see his grandmother, Jaja Aziyo. She was excited to see her grandson after almost a whole year. Apio helped her weed the cassava garden. He was given a hen in appreciation for the work he did.

When the third week started, he returned home to help his parents and prepare for the new term. He would clean the compound, wash dishes and fetch water. His mother was very happy with her industrious boy. By the start of the term, Mr Lapoya had already banked Apio's school fees and bought all the requirements ready to begin the second term.

Questions

(a) How did Apio perform in the end of term examination?

_____

_____

(b) Who is Mr. Kooke?

_____

_____

(c) Why was Apio punished by his class teacher?

_____

_____

(d) In which week did Apio visit his grandmother?

_____

_____

(e) What did Apio's grandmother do in appreciation for the work he did?

_____

_____

(f) How long was Apio's holiday?

_____

_____

(g) Give a word (s) similar in meaning to the following as used in the passage:

(i) appreciation: _____

(ii) industrious: _____

(h) What lesson do you learn from Apio?

_____

_____

(i) Suggest a suitable title to the passage.

_____

_____

52. **Read the notice below carefully and, in full sentences, answer the questions that follow.**

P.7 PARENTS' MEETING

The Head teacher, Nsangi P/S invites all P.7 parents for a meeting on Saturday, 24th March 2018. The meeting will begin at 10:00 a.m and end at 1:00p.m and lunch will be served after the meeting.

Agenda

1. Prayer
2. Adoption of the agenda
3. Communication from the chair
4. Reactions from the chairperson's communication
5. Balancing subjects and Secondary school choices
6. Primary Seven tour to Egypt in November 2018.

Nalule Rebecca

Head teacher – Nsangi P/S

Questions

(a) What is the notice about?

_____

_____

(b) Who wrote the notice?

_____

(c) When will the meeting be held?

_____

_____

(d) Where will the meeting be held?

_____

_____

(e) When will the meeting end?

_____

_____

(f) What will be done before the meeting begins?

_____

_____

(g) Why is Primary Seven going to Egypt in November?

_____

_____

(h) Write P/S in full:

_____

_____

(i) How many items does the agenda have?

_____

_____

(j) What will be the work of the chairperson during the meeting?

_____

_____

53. **Read the poem below very carefully and, in full sentences answer the questions that follow.**

Examinations, Examinations,
Just a mere mention of your name,
Makes me tremble and quake all day,
And I start running up and down,
Because I am not ready for you,
I am ever playing and watching TV.

Examinations, Examinations,
By whom were you created?
Why do you put us on tension?

Because we have to prepare for you,
To escape punishment of our tough parents,
If we don't perform well.

Examinations, Examinations,
You are not fair and considerate,
You determine our destiny in a short time,
Imagine sitting P.L.E in two days!
To determine our future forever,
And a final ruling is made.
(By Kibirige Paul)

Questions:

(a) How many stanzas are in the poem?

_____

_____

(b) What is the writer talking about in the poem?

_____

_____

(c) What happens when the writer hears about an examination?

_____

_____

(d) What makes the writer run up and down during examinations?

_____

_____

(e) Why is the writer not ready for examinations?

_____

_____

(f) How bad are examinations according to the second stanza?

_____

_____

(g) Give another word or group of words to mean:

(i) tremble _____

(ii) tension_____

(h) How does the writer describe examinations in the last stanza?

_____

_____

(i) Suggest a suitable title for the poem.

_____

_____

54. **Arrange the following sentences to form a meaningful composition.**

(a) The bad habits may expose them to HIV/ AIDs and unwanted pregnancies.

(b) However, if holidays are not well planned for, they may come with problems.

(c) Uganda has an interesting school calendar.

(d) It is therefore important that children sit together with their parents to make a good holiday plan.

(e) This calendar has three terms and three holidays.

(f) One of the problems being, joining bad groups for bad habits.

(g) Of the three holidays, December holiday is the longest.

(h) This is also the time they visit their relatives and friends too.

(i) During the December holidays, children get enough time to relax from school work and help their parents with home chores.

(j) Apart from visiting friends and relatives, some children also go for trips.

_____

_____

_____

_____

_____

_____

_____

_____

_____

_____

_____

_____

_____

_____

_____

55. **Your Head teacher has informed you that the deadline for P.L.E Registration is 30th March , 2018. A fee of 70,000/= (Seventy thousand shillings) has been charged to facilitate the registration. You are also required to have a list of four choices of secondary schools you hope to join next year. These must be in their order of preference. Write a letter to your parents or guardian informing him/ her about that. Suggest at least one school which you feel you should join and why you should join it. Use your school address.**

Kabojja Junior School
P. 7 Term I Revision Test 2020 (Set II)
Mathematics.
Time allowed: 2 hours and 30 minutes

Name: _____ Stream: _____

SECTION A (40 marks)

1. Work out: 65 + 44

2. Write in words: 93,044.

3. Given that set M = {a, c, d, y}. How many subsets does the set have?

4. Find the highest number of girls that can share 12 and 16 apples without leaving a remainder in each case?

5. After covering $^{5}/_{12}$ of the journey, Thembo still had 35km to go. How far was the whole journey?

6. Simplify: $^{-}4 - {}^{-}11$

7. By selling a turkey at sh. 67,000, a trader makes a loss of sh. 7000. Calculate the buying price for the turkey.

8.

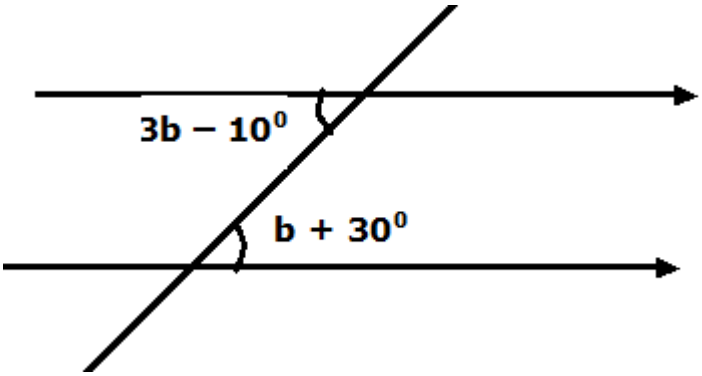

Find the value of b in the figure drawn below.

9. Work out the median of the following scores: 36 , 50 , 72 , 44 , 16 and 50.

10. Change 15m/sec to km/hr.

11. A doctor had $3\ ^{1}/_{5}$ litres of a vaccine. If he administered 40ml to each child, how many children received the vaccine?

12. Given that x = 3, c = 5 and n = $^{-}2$, evaluate x + (c – n)

13. A man borrowed sh. 800,000 from a credit and savings Association which changes a simple interest rate of 15% per annum. Calculate the simple interest the man paid back after a period of 9 months.

14. Express 6013.2 in standard form.

15.

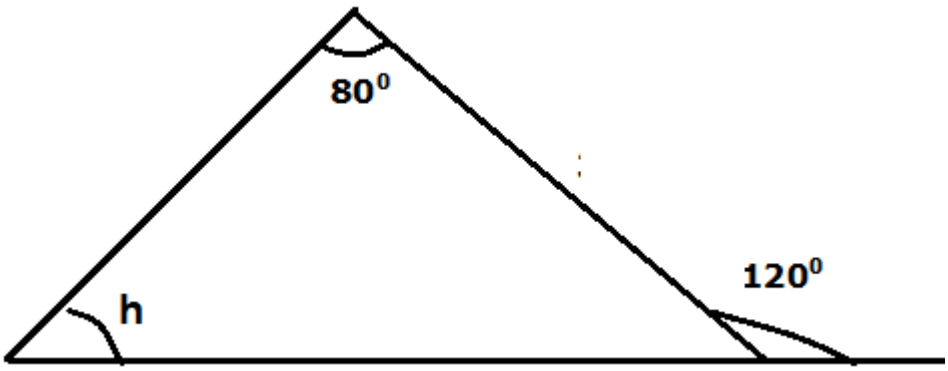

Find the size of the angle marked **h** in the figure below.

16. Find the next number in the sequence: 8, 4, 2, 1, _____

17. Use distributive property to work out $(14 \div 6) + (70 \div 6)$

18. Solve the inequality: $4k - 9 < 3$

19. Convert 5.08Kg to grams.

20. Today is Thursday. What day of the week was it 19 days ago?

Section B

21.

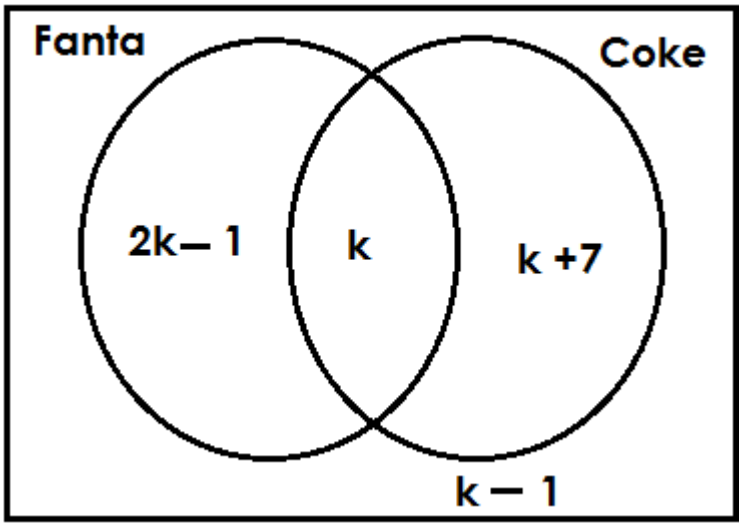

The Venn diagram below shows the guests who attended a party and the type of soda they took.

(a) If 30 guests took only one type of soda, work out the value of k. **(2 marks)**

(b) How many guests altogether attended the party? **(3 marks)**

22. Nakato went to the market with sh. 30,000 and bought the following items:

3 bars of soap at sh. 3500 per bar

2 ½ litres of milk at sh. 1500 per half litre

2500gms of sugar at sh. 3600 per Kg

(a) How much money did Nakato spend altogether? **(4 marks)**

(b) How much money did Nakato remain with after paying for all the above items? **(1 mark)**

23. A water tank is $^{2}/_{3}$ full. When 3000 litres are drawn from the tank, it becomes ¼ full. How many litres can it hold when $^{5}/_{6}$ full? **(5 marks)**

24. Two radio stations A and B read an MTN advertisement at intervals of 30 and 50 minutes respectively. If they both read the advertisement together for the first time:

(a) after how many hours will they next read the advertisement together? **(3 marks)**

(b) how many times will radio station A have read the advertisement by the time they again read it together? **(1 mark)**

25(a) Using a pair of compasses, a ruler and a pencil only. construct a triangle MKL where KL = 7cm, angle LKM = 105^0 and angle MLK = 30^0. **(4 marks)**

(b) Measure length LM. **(1 mark)**

26(a) A father is 46 years old. A son is 20 years old. How many years ago was the father thrice as old as the son? **(2 marks)**

(b) Solve: $3(2p - 1) - 4(p + 3) = 1$ **(3 marks)**

27. A motorist drove from Kampala to Masak at a steady speed of 58km/hr for 2 hours. He stopped at Masaka for 20 minutes. He later continued from Masaka to Mbarara covering a distance of 120km at a steady speed of 72km/hr. Calculate the motorist's average speed for the whole journey from Kampala to Mbarara.

(6 marks)

28.

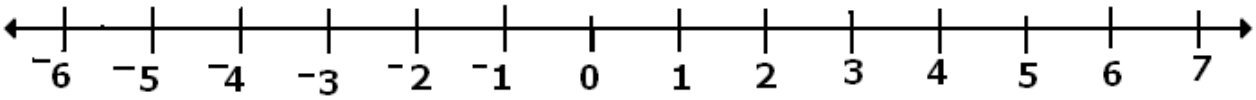

Use a number line to work out $^{-}4 + {}^{+}7$ **(3 marks)**

29. A school has 33 classrooms. 13 of the classrooms have 45 pupils each and the rest have 35 pupils each.

(a) How many pupils are in the school? **(3 marks)**

(b) The pupils in the school were given 8995 exercise books that they shared equally, how many books did each pupil get? **(2 marks)**

30.

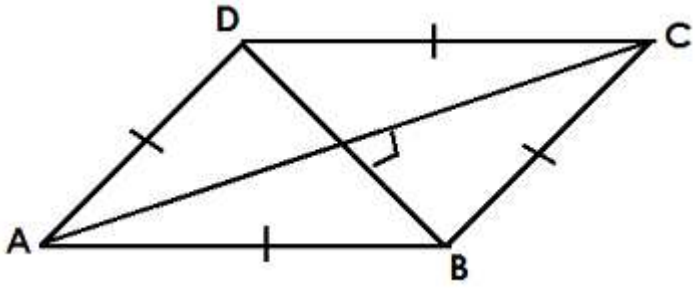

The figure below shows rhombus ABCD where AC = 24cm and BD = 18cm.

(a) Find its area. **(2 marks)**

(b) Calculate its perimeter. **(4 marks)**

31(a) Subtract: $10110_{two} - 1011_{two}$ **(2 marks)**

(b). Given that $201_{ik} = 25_{seven}$. **(3 marks)**

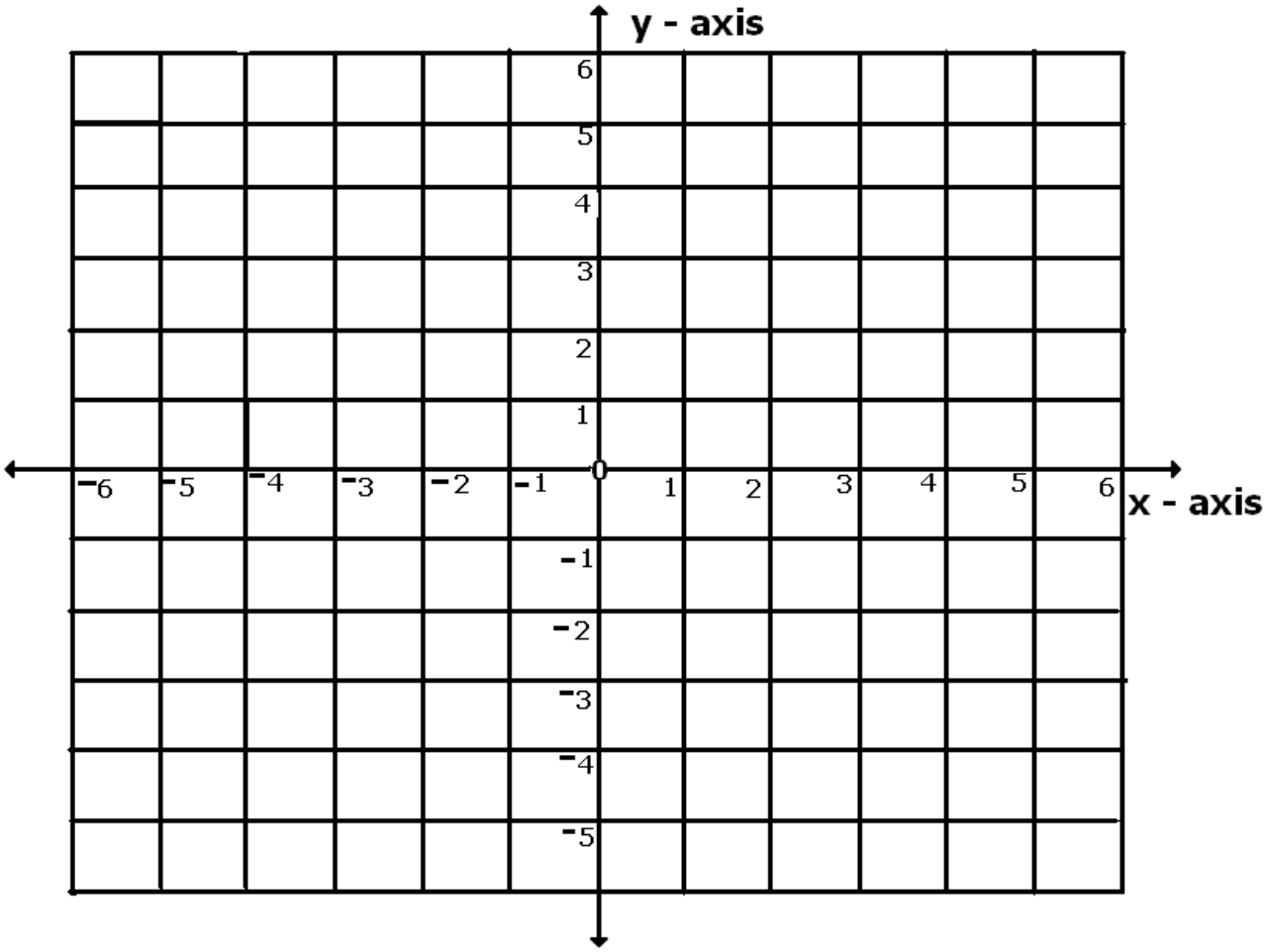

32(a) Plot the following points on the grid below: A(¯2 , 4) , B(4 , 4) , C(3 , ¯2) , D(¯2 , ¯2) **(4 marks)**

(b) Join points A to B, B to C, C to D and D to A and name the figure formed. **(2 marks)**

Kabojja Junior School
P. 7 Term I Revision Test 2020 (Set II)
Integrated Science
Time allowed: 2 hours and 15 minutes

Name: _____ Stream: _____

SECTION A (40 marks)

1. Name the part of a plant where food is made.

_____

2. What type of bees make honey in a hive?

_____

3. Why is a parrot grouped under climbing birds?

_____

4. State what is formed when light is blocked by an opaque object.

_____

5. Apart from crop rotation, give any other way farmers can control pests without spraying using chemicals.

_____

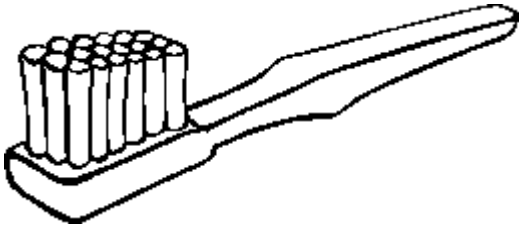

The diagram below shows a tool used to clean our body. Use it to answer questions 6 and 7.

6. State the use of such a tool.

_____

7. Give the item that is used together with such a tool.

_____

8. What type of immunity does a person acquire after recovering from a disease?

_____

9. Apart from hearing, give the other function of the human ear.

_____

10. Why should babies be fed on foods rich in proteins?

_____

11. How is hydrochloric acid in the stomach useful during food digestion?

_____

12. State one structural difference between arteries and veins.

_____

13. Name the body organ that helps a person to detect bad smell.

_____

14. Why should a good house have ventilators?

_____

15. Give one danger of alcohol to a person who uses it daily.

_____

16. Why does the bimetallic strip bend when heated?

_____

17. How can a person get infested with hook worms?

_____

18. Give one reason why farmers keep cattle on a ranch.

_____

19. Name one material from which a hutch is made.

_____

20. Give one example of a chemical change.

_____

21. How are the lungs useful in the body?

_____

22. State one cause of soil erosion.

_____

23. Why should clothes be socked before washing them?

_____

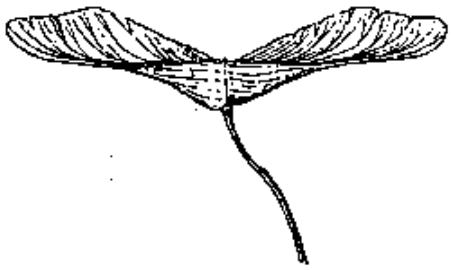

The diagram below is of a seed. Use it to answer questions about it.

24. How is such a seed dispersed?

_____

25. Give a reason for your answer in 24 above.

_____

26. State the importance of water and sanitation as an element of Primary Health Care.

_____

27. Name one disease that attacks the eyes besides trachoma.

_____

28. How can the sun be used as an energy resource?

_____

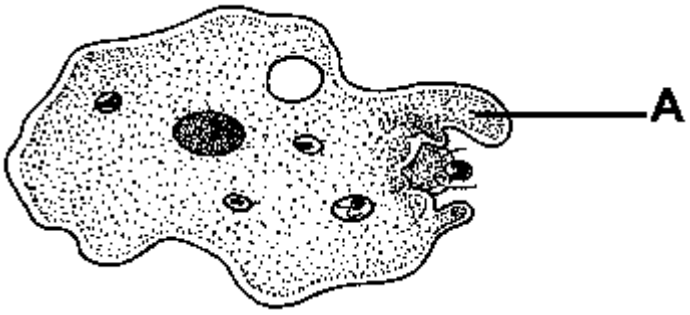

The diagram below shows a unicellular organism. Use it to answer questions 29 and 30.

29. Name part marked A.

_____

30. How does such an organism reproduce?

_____

31. Name the process by which liquid changes into vapour on heating.

_____

32. How does a clay lined charcoal stove help to conserve trees?

_____

33. What advice do you give to a mother whose baby has kwashiorkor?

_____

34. Give one difference between a frog and a chameleon.

_____

35. State the best method a P.7 child can use to protect oneself from AIDS.

_____

36. Give one example of a root tuber.

_____

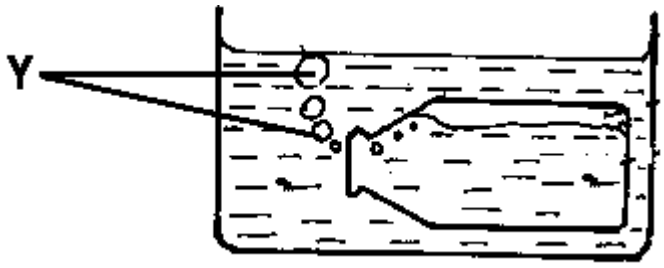

The diagram below shows a property of air. Use it to answer questions 37 and 38.

37. Name the property of air shown.

_____

38. What does Y represent?

_____

39. How does the boiling of drinking water help to prevent cholera?

_____

40. Apart from the style scar, name the other scar found on a fruit.

_____

Section B (60 marks)

41(a) Name one type of poultry kept by farmers.

_____

(b) Apart from eggs, give one other product from poultry.

_____

(c) Why is deep litter system the most suitable system for urban commercial poultry farming?

_____

(d) How do crop farmers benefit from poultry keeping?

_____

42(a) State the group of musical instrument to which a drum belongs.

_____

(b) How does a drum produce sound?

_____

(c) Give one factor that determines the pitch of sound produced by a drum.

_____

(d) How can the community make use of the sound produced by the drum?

_____

43.

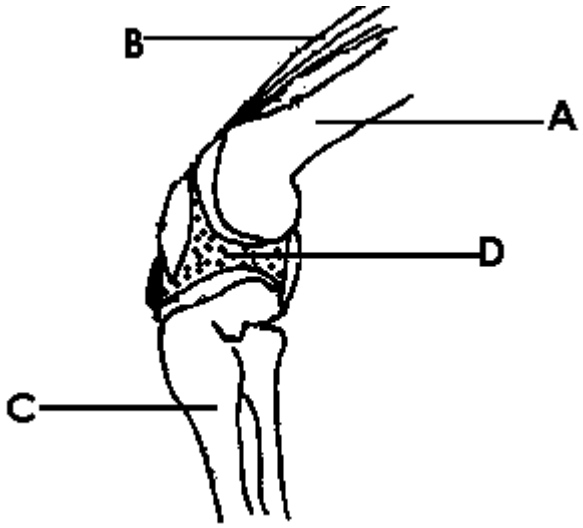

The diagram below is of a joint. Use it to answer questions that follow.

(a) What type of movable joint is shown in the diagram above?

_____

(b) Name part labeled B.

_____

(c) What role does substance D play at a joint?

_____

(d) State one injury that can occur at a joint.

_____

44(a) Apart from deforestation, give one human activity that can lead to drought.

_____

(b) How does drought affect crop production?

_____

(c) State one activity performed by farmers in the wet season.

_____

(d) Why should farmers plant crops at the beginning of a rainy season?

_____

45(a) Give one example of a medical drug.

_____

(b) How are medical drugs useful in the body?

_____

(c) Why should medical drugs be prescribed before they are taken?

_____

(d) Give one reason why one should complete the recommended drug for a particular illness.

_____

46.

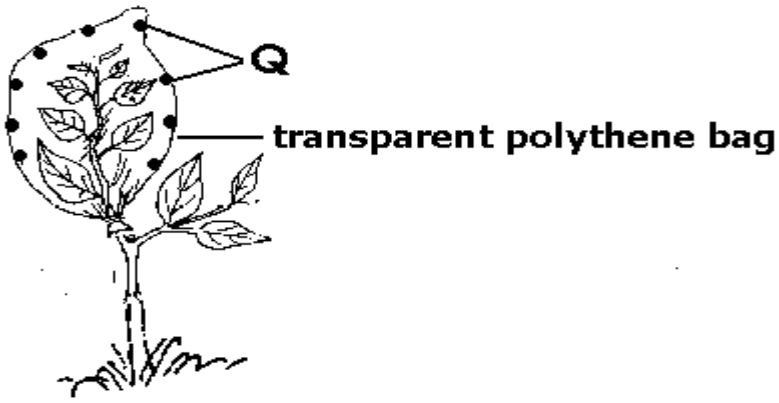

The diagram below shows one of the processes that occur in plants. Use it to answer questions that follow.

(a) Name the process shown.

_____

(b) How is part Q formed?

_____

(c) State one factor that affect such a process.

_____

(d) In which way does the process shown benefit the environment?

_____

47(a) To which group of mammals do cats belong?

_____

(b) Give a reason for your answer in 47(a) above.

_____

(c) How are mammals different from other vertebrates?

_____

(d) Give one example of a sea mammal.

_____

48(a) State any two causes of dehydration.

(i) _____

(ii) _____

(b) Why is sugar used during the making of sugar salt solution?

_____

(c) Which hygiene practice is done before making a sugar salt solution?

_____

49. **The table below shows immunisable diseases, vaccine given against and the site for immunization. Study it and complete it correctly.**

Diseases	**Vaccines**	**Sites**
_____	BCG	Right upper arm
Tetanus	_____	Left upper thigh
Measles	Measles vaccine	_____
_____	Polio vaccine	mouth

50(a) Give one example of a living component of the environment.

_____

(b) What do animals get from plants growing around them?

_____

(c) Why are plants taken to be producers in the food chain?

_____

(d) State the role played by bacteria in a food chain.

_____

51(a) Name one method used to make muddy water clear.

_____

(b) Why is unclean water not good for drinking?

_____

(c) Give two ways of making unclean water safe for drinking.

(i) _____

(ii) _____

52(a) Name the blood component that increase body immunity.

_____

(b) Apart from severe bleeding, state any other cause of anaemia in humans.

_____

(c) State any one germ that attacks the red blood cells.

_____

(d) Give one component of plasma.

_____

53(a) Apart from weathering, state the process by which soil is formed.

_____

(b) How is water useful in the soil?

_____

(c) State one way of conserving water in the soil.

_____

(d) Give one example of a living component of soil.

_____

54.

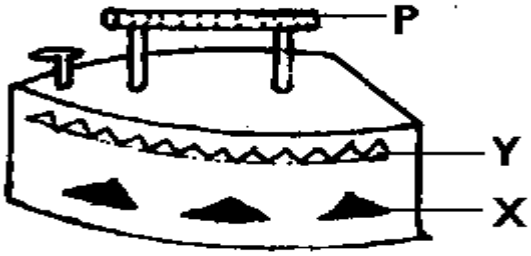

The diagram below is of a charcoal iron box. Use it to answer questions that follow.

(a) Name one material used to make part P.

_____

(b) Give a reason for your answer in 54(a) above.

_____

(c) How are holes marked Y different in function to holes marked X?

_____

(d) Give the fuel used in the device shown above.

_____

55(a) Name the type of teeth used for biting food.

_____

(b) How are the molar teeth adapted to their function?

_____

(c) Name one disease of the teeth.

_____

(d) How can one maintain the teeth in a good health condition?

_____

KABOJJA JUNIOR SCHOOL

P.7 TERM I Revision Test 2020 (Set II)

Social Studies and Religious Education

Time allowed: 2 hours and 15 minutes

Name:_____**Stream**:_____

SECTION A (40 marks):

1. The boy was going to school in the morning and the sun was in front of him. To which direction was he going?

   _____

2. Mention the country in the Horn of Africa that was not colonized.

   _____

3. Give one example of a fold mountain in Africa.

   _____

4. In which way did IBEACO, as a trading company, benefit from the construction of the Uganda railway?

   _____

5. Why is the year 1964 important in the political history of Tanzania?

   _____

   _____

6. Give one contribution of the Portuguese to the development of farming in East Africa.

   _____

7. What term refers to the "spinning of the earth on its axis"?

   _____

8. Why do farmers in rural areas need feeder roads?

   _____

9. What is foreign influence?

_____

_____

10. Differentiate between the Scramble for and the partition of Africa.

_____

_____

_____

11. Give the main reason for the formation of common markets.

_____

12. Which arm of the government enforces the law?

_____

13. Give one reason why the British decided to use the African traditional leaders to rule on their behalf.

_____

14. Name the rebellion of the people of Sudan against the Egyptian rule.

_____

15. When does the Electoral commission organize a repeated election in Uganda?

_____

16. Why is tourism regarded as an invisible exports?

_____

_____

17. Give one factor that influences population increase in an area.

_____

18. How did the nomads like the Iteso benefit from being the neighbour of the crop growing Bantu?

_____

19. How would you show Nalubaale power station on a map?

20. Suggest a reason why Capt F.D. Lugand restored Omukama Kasagama to his throne.

_____

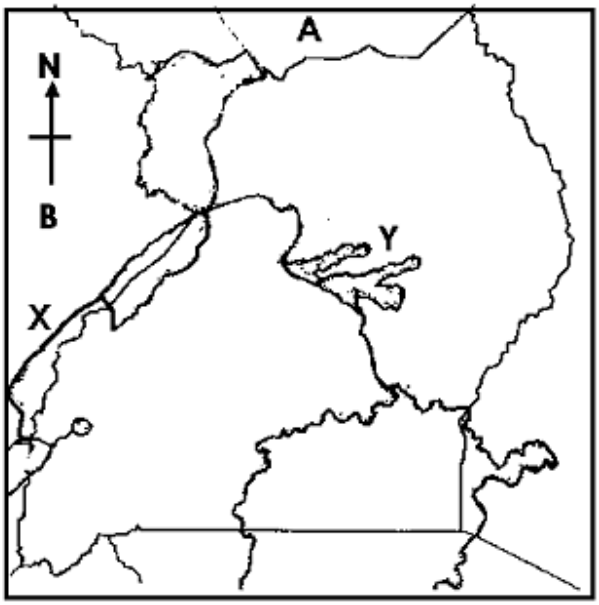

Use the map below to answer questions 21 – 24.

21. Name the river marked X.

_____

22. Why does the lake marked Y have a lot of vegetation on it?

_____

23. Compare countries A and B in terms of location.

_____

24. Draw the latitude marked O^o on the map.

25. Name the first hospital to be opened by the British protectorate government in Uganda.

_____

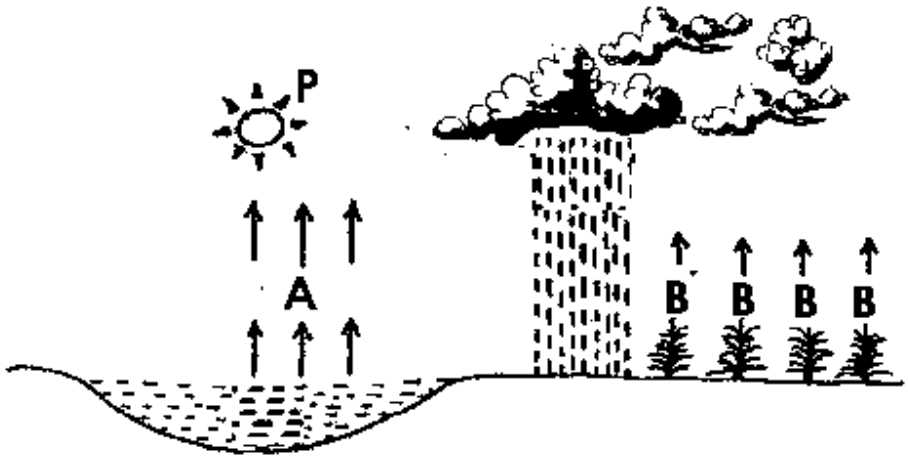

Use the diagram below to answer questions 26 – 28.

26. Name the process that takes place at BBB.

_____

27. Which role does the feature marked P play in the formation of the above rain?

_____

28. Which areas receive the above rainfall?

_____

29. Who is the current Inspector General of Police in Uganda?

_____

30. Why was Sir Samuel Baker unpopular among the people of Bunyoro during his reign as the governor of the Equatorial Province?

_____

31. Name the Black American Pan Africanist who encouraged Africans to co – operate and improve their welfare through education.

_____

32. Suggest one way of controlling child abuse in Uganda.

_____

33. Which tax do the people of Uganda pay when paying for goods and services?

_____

34. How are small scale industries important to people in rural areas?

_____

35. How were horst mountains formed?

_____

For questions 36 – 40, answer Christianity or Islam "BUT NOTE" both.

36. **Either:** Name the food that God gave to the Israelites during Exodus.

_____

Or: Name one thing Muslims are not supposed to eat.

_____

37. **Either:** Why did God break His relationship with man?

_____

Or: Give one reason why Allah sent away Adam and Hawa from Jana.

_____

38. **Either:** Why is Mt. Sinai important in Christianity?

_____

Or: Why is Mt. Hiira important in Islam?

_____

39. **Either:** Give one reason why Christians fast.

_____

Or: Give one reason why Muslims fast.

_____

40. **Either:** Why do Christians close eyes when praying?

_____

Or: Why do men sit separately from women during prayer?

_____

Section B (60 marks)

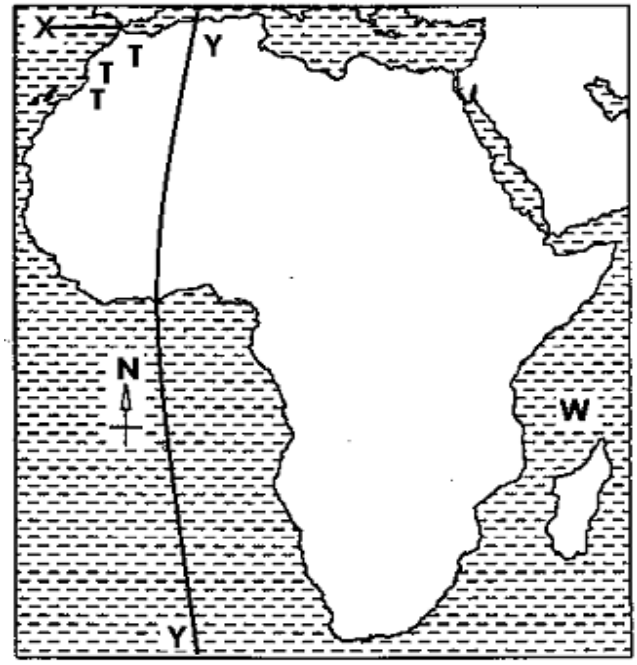

Use the map below to answer question 41.

43(a) Name the strait marked with letter X

_____

(b) Identify the mountain ranges marked T T T.

_____

(c) Give one way in which the water body marked W is economically important.

_____

(d) How is the Meridian marked Y important in the world?

_____

42(a) Name the largest continent in the World.

_____

(b) Identify the flattest and the driest continent in the world.

_____

(c) Name the largest ocean in the world.

_____

(d) Why is the continent of Antarctica not so important man?

_____

43(a) Who was the first Christian missionary to arrive in East Africa?

_____

(b) Give one reason why the Christian missionaries found it difficult to teach Christianity to the Africans.

_____

(c) Which country was trying to colonize Buganda Kingdom at the time Kabaka Muteesa I invited Christian Missionaries?

_____

(d) Why did Sir Charles Gordon send Emin pasha to Buganda in 1876?

_____

44(a) Who were the first explorers to come to East Africa?

_____

(b) Name the first White man to see Mt. Kenya.

_____

(c) Why were many early European explorers to Uganda fearing to pass through Kenya?

_____

(d) Name the European explorer who died on the Bussa falls on river Niger.

_____

45(a) Which type of vegetation covers the tropical region?

_____

(b) Why are areas along the Equator covered by thick forests?

_____

(c) How is population increase dangerous to the forests?

_____

(d) How do mangrove forests support the development of navigation?

_____

46(a) Which city in East Africa started as a store for tools.

_____

(b) What solution did the British put in place when the Africans refused to do the construction work of the Uganda railway?

_____

(c) Give one reason why the Nandi were violent to the builders of the Uganda railway.

_____

(d) Why was Lord Baron Delamere unpopular among the people of the Kenya highlands?

_____

47(a) What is climate?

_____

_____

(b) How are the Oases important to farmers who live in deserts?

_____

(c) Mention any one gas that is responsible for the increase of the world temperatures.

_____

(d) The arrow of the wind vane is pointing to the North East when the wind is blowing. To which direction is the wind blowing?

_____

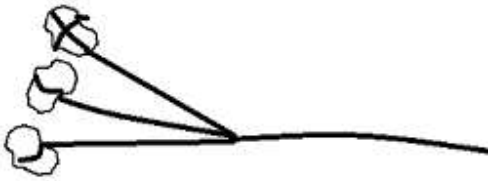

48(a) Of what use was the tool below for early man?

_____

(b) What effect did the beginning of farming have on early man's way of life?

_____

(c) Why is Dr. L.S.B. Leakey remembered in the history of East Africa?

_____

(d) How did early man use fire to improve his life?

_____

49(a) Mention the type of rule the British used in Uganda.

_____

(b) Give one positive economic result of colonial rule in Uganda.

_____

(c) State one reason why it was difficult for colonies like Kenya to gain independence.

_____

(d) Give one way in which Uganda, Kenya and Tanzania are related in their political history.

_____

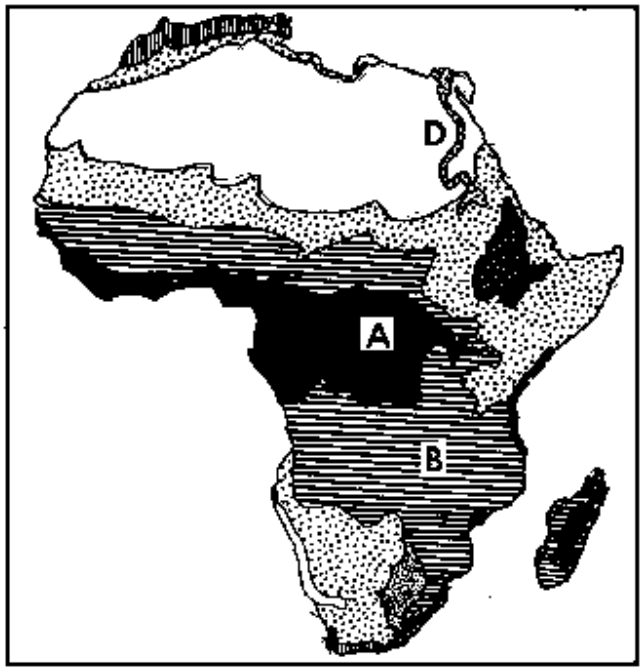

Use the map below to answer question 50.

50(a) Which main economic activity is carried out in the climatic region Shaded [redacted]

_____

(b) Name the vegetation found in the area marked B.

_____

(c) Identify the climate experienced in the area marked A.

_____

(d) Name the river marked D.

_____

For questions 51 – 55, answer either Christianity or Islamic but Not both.

51. **Either**: (a) Give one way Jesus used to help this foster father during His child hood.

_____

(b) Name the angel who brought the Good news to Virgin Mary about the birth of Jesus.

_____

(c) Which period in Christianity begins on Ash Wednesday and ends of Palm Sunday?

_____

(d) How was Jesus related to Joseph the carpenter?

_____

Or: (a) Give one way prophet Muhammad used to help his uncle during his childhood.

_____

(b) Name the angel who brought the first message to prophet Muhammad.

_____

(c) In which month of the Islamic calendar did Allah reveal the Qur'an to prophet Muhammad?

_____

(d) How was prophet Muhammad related to Khadijah?

_____

52. **Either**: (a) State the importance of the following sacraments.

(i) Baptism:

_____

(ii) confirmation:

_____

(b) Give any one reason why Christians marry.

_____

(c) Which event marked the beginning of Holy Eucharist?

_____

Or: (a) State the importance of the following pillars of Islam

(i) paying zakat

_____

(ii) Fasting in the holy month of Ramadhan

_____

(b) Give any one reason why Muslims marry.

_____

(c) Which event marked the beginning of the Islamic calendar?

_____

53. **Either**:(a) Mention any two beliefs common to both Christians and Muslims

(i) _____

(ii) _____

(b) Give any two ways in which Christians are similar to Muslims in practices.

(i) _____

(ii) _____

Or: (a) Mention any two beliefs common to both and Muslims Christians.

(i) _____

(ii) _____

(b) Give any two ways in which Muslims are similar to Christians in practices.

(i) _____

(ii) _____

54. **Either**: Complete the table below correctly.

Apostle	**Remembered for**
Thomas	_____
_____	Betrayed Jesus Christ
_____	Loved Jesus most
_____	Became the leader of the apostles after the ascension of Jesus.

Or:

_____	First prophet in Islam
Halima	_____
_____	Father of Aisha
_____	Became the leader of the Muslims after the death of prophet Muhammad.

55. **Either: "Do not come any closer take off your sandals because you are standing on Holy ground".**

(a) Who said the above words?

_____

(b) To whom were the above words said?

_____

(c) Name the place where the above words were said.

_____

(d) Name the place where Jesus was arrested.

_____

Or: "Hajj is Arafah".

(a) Who said the above words?

_____

(b) Mention any one historical event that took place at Arafah.

_____

(c) In which month of the Islamic calendar is Hajj preformed?

_____

(d) Mention one city where pilgrims go for Hajj.

_____

"Work Harder Please!"