Plot 48 Muwayire Rd (behind IHK Hospital)
P.O.BOX 5337, Kampala - Uganda
Tel: 256783111908
Email: info@stagnes.co.ug
Website: www.stagnes.co.ug

P.2 LITERACY 1A CLASS WORK

WEEK THREE

SHAPES AND SOLIDS

EXERCISE

1.

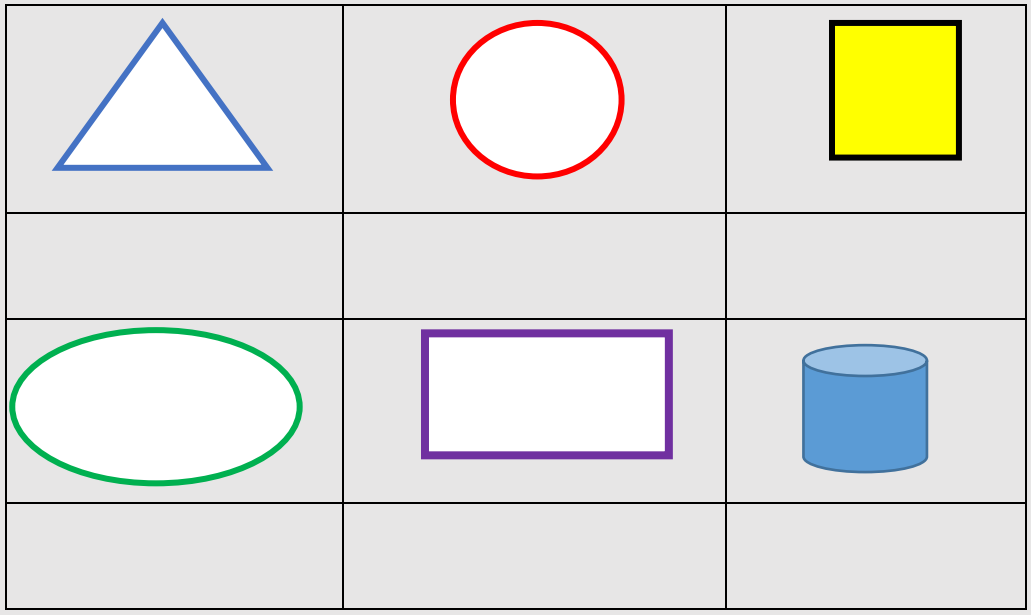

Name these shapes

2.

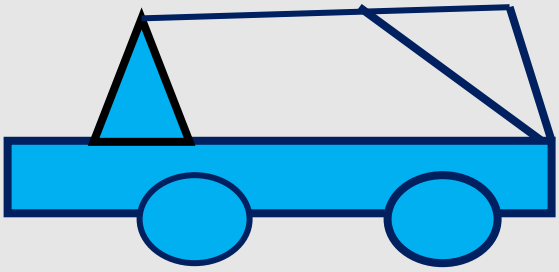

Name the shapes on this car below

3. Match correctly

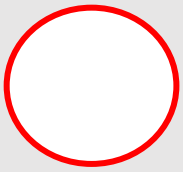	Circle
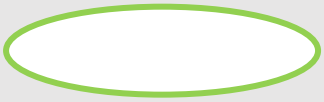	Oval
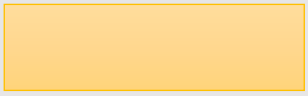	Rectangle
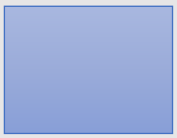	Square
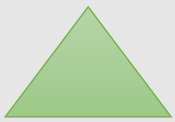	Triangle

LESSON 2

SOLIDS

A solid is a material of only one substance e.g

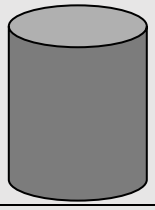	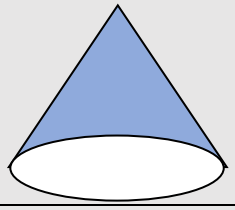	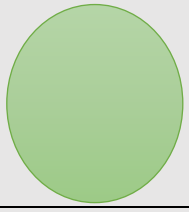
Cylinder	Cone	Sphere
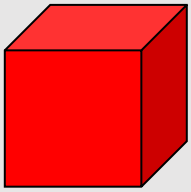	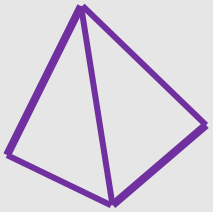	
Cube	Pyramid	

Exercise

1. Name the shapes in the following solids

   Cube ----------

   Sphere----------

   Pyramid----------

   Cylinder------