SUCCESS INTEGRATED PRIMARY SCHOOL

Pre-Mock Examination (Set 5), 2020

Social Studies and Religious Education

Time allowed: 2 hours and 15 minutes

INDEX NUMBER									

NAME: _____

Signature: _____

District _____

Date _____

EXAMINER'S USE ONLY

A	
B	
TOTAL	

Read the following instructions carefully:

1. **The paper is made up of section A and B.**
2. **Section A has 40 short answer questions (40 marks).**
3. **Section B has 15 questions (60 answers).**
4. **Answer ALL questions. All answers to both section A and B must be written in the spaces provided.**
5. **All answers must be written in blue ink.**
6. **Any handwriting that cannot easily be read will lead to loss of marks.**
7. **Unnecessary alteration of work may lead to loss of marks.**
8. **Show all the necessary side work in pencil.**

PARENT'S COMMENT	SIGNATURE

Section A.

1. Name one domestic animal that helps a farmer in the garden.

   _____

2. Mention one country which joined the East African Community in 2007.

   _____

3. Give one way children can help their parents to keep security at home.

   _____

4. How do Newspapers in Uganda benefit business people?

   _____

5. State one reason why NEMA is chasing people who have settled in swamps.

   _____

6. Why did the British use African – kings and chides in their administrations?

   _____

7. Mention one way democracy is practiced in schools.

   _____

8. Give one reason for promoting culture in our societies.

   _____

9. Why is it difficult to control population growth in East African countries?

   _____

10. State one importance of irrigation farming to the farmers who carry it out.

    _____

11. Mention one group of people who help in controlling traffic on roads.

    _____

12. Why is it important for people to respect laws in their country?

    _____

13. How did chief Awich resist British rule in Acholi?

_____

14. State one reason why some rivers have their sources in highland.

_____

15. In which way can school rivers have their sources in highlands.

_____

16. Mention one item of trade early Arab slave traders brought to Uganda.

_____

17. Apart from 1900 Buganda agreement, mention another agreement the British signed to spread their rule in Uganda.

_____

18. Give one way leaders promote unity in the country.

_____

19.

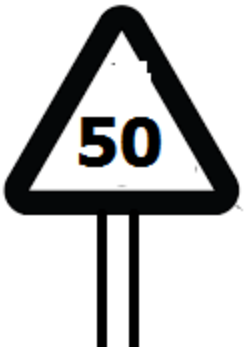

State the importance of the road sign below.

_____

20. Mention the way real object are represented on the map.

_____

21. Give any one method of preventing fresh from rotting.

_____

22. Why should people in East Africa be happy with the work of missionaries?

_____

23. State one way commercial banks promote development in a country.

_____

24. Apart from game parks, where else are wild animals found?

_____

25. In which way does a good transport network lead to the growth of industries in a country?

_____

26.

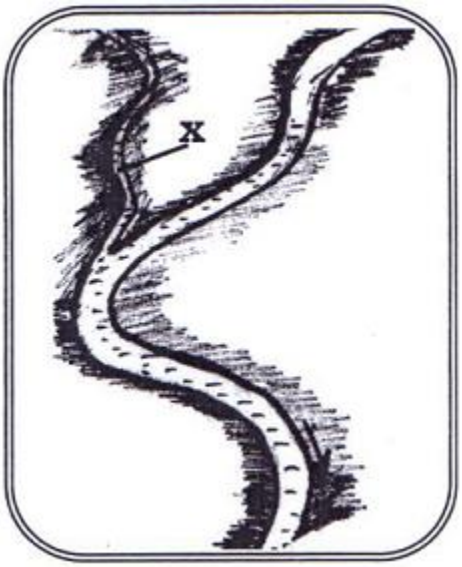

Name the part of the river labeled with letter X.

_____

27. Why does the government of Uganda spend money on conducting population census?

_____

28. Why are the longitude that show the location of East Africa numbered in degrees East?

_____

29. Name the Kanaka of Buganda who welcomed Henry Murton Stanley in his palace.

_____

30. Which natural vegetation in Africa is evergreen?

_____

31. How did Governor Hesketh Bell help Uganda to develop economically?

_____

32. What is the importance of a weather station in a school?

_____

33. Why do towns have dense population than village areas?

_____

34. Name one mountain in South Africa formed by volcanic activiity.

_____

35. Give one reason why a school should make a budget before speeding the school fees it has collected.

_____

For questions 36 – 40 answer either Christian or Islam but not both.

36. **Either:** Give the Christian leader who gives the sacrament of confirmation.

_____

Or: Give the Moslem leader who leads prayers.

_____

37. **Either:** Why shouldn't a Christian fear death?

_____

Or: Why shouldn't a Moslem fear death?

_____

38. **Either:** In which one way did Jesus Christ prove to his followers that he was the son of God?

_____

Or: In which one way did Prophet Mohammad prove that he was Allah's messenger?

_____

39. **Either:** Why did God ask Abraham to sacrifice his son?

_____

Or: Why did Allah reveal the Quran to Prophet Mohammad?

_____

40. **Either:** State one way of reconciling with one another in Christianity.

_____

Or: State one way Moslems forgive one another.

_____

Section B

41(a) Name the local government until which settles disputes in villages.

_____

(b) Which ministry was in charge of the recent concluded LCI elections?

_____

(c) State two ways elections are important to a country.

(i) _____

(ii) _____

42(a) Mention one country in Africa which got independence through rebellions.

_____

(b) Why were Africans defeated by Europeans during colonial period?

_____

(c) State two results of rebellions Africans staged against colonialists.

(i) _____

(ii) _____

43(a) Give the meaning of natural resources.

_____

(b) Mention any two natural resources that have been used by people to promote development.

(i) _____

(ii) _____

(c) State one way unskilled labour has affected the use of natural resources in East Africa.

_____

44(a) What is the meaning of the word "communication"?

_____

(b) Mention any two examples of traditional communication.

(i) _____

(ii) _____

(c) Why has the government promoted the setting up of many radio stations in Uganda?

_____

45(a) Which area in East Africa was known as interlacustrine region?

_____

(b) Name interlacustrine kingdom that was formed in Kenya.

_____

(c) State two ways kingdoms promote culture among people to those communities.

(i) _____

(ii) _____

46.

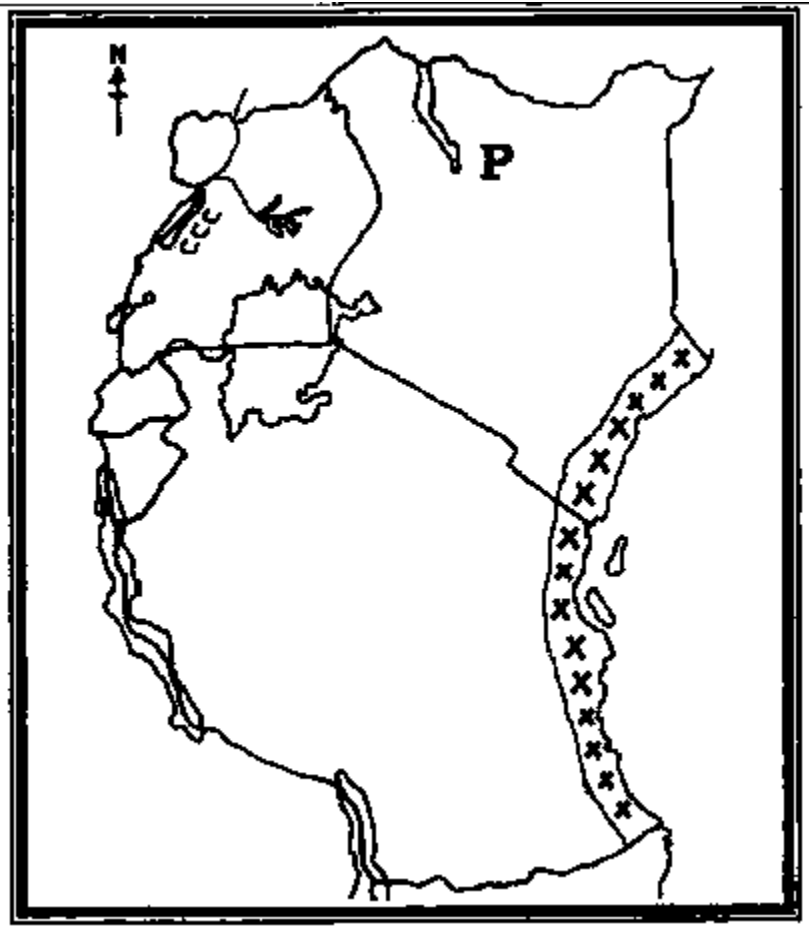

Study the map below and answer questions that follow.

(a) What name did Arabs give to the area marked xx on a map?

_____

(b) Name the economic activity which is expected to start in area ccc

_____

(c) State one problem that has been created by the activity you have mentioned in 46b above.

_____

(d) Name the lake marked with letter P on the map.

_____

47(a) Write down two examples of sports activities at school

(i) _____

(ii) _____

(b) State one importance of sport activities to a child in school.

_____

(c) Give two problems schools face when promoting sports activities.

(i) _____

(ii) _____

48(a) State any two children's rights which adults deny children from doing.

(i) _____

(ii) _____

(b) Give two ways of stopping parents from denying children their rights.

(i) _____

(ii) _____

49. **Match A with B correctly.**

A	B
Gipiir and Labong	Bunyoro
Isaza and king of Hell	Baganda
Mundu and Seera	Bagisu
Kintu and Nambi	the Luo

(i) _____

(ii) _____

(iii) _____

(iv) _____

50(a) Who proposed the construction of the Uganda railway?

_____

(b) Why was the above mentioned railway line called so and yet it passed through Kenya?

_____

(c) Mention two results of the construction of the Uganda railway.

(i) _____

(ii) _____

For questions 51 – 54 answer either Christianity of Moslem but not Both.

51. **Either:** (a)Give two examples of good advice a Christian can give to a friend in need.

(i) _____

(ii) _____

(b) State two reasons why Christians should follow good advice from friends.

(i) _____

(ii) _____

Or: (a) Give two examples of good advice a Moslem can give to a friend in need.

(i) _____

(ii) _____

(b) State two reasons why Moslem should follow good advice from friends.

(i) _____

(ii) _____

52. **Either:** (a) What name is given to a tenth of what Christians give to God in church?

_____

(b) State two ways Christians benefit from giving tithe.

(i) _____

(ii) _____

(c) How does God reward people who give tithe?

_____

Or:(a) What name is given to alms Moslems give to help the poor?

_____

(b) State two ways alms giving is important to a Moslem.

(i) _____

(ii) _____

(c) How does Allah reward a Moslem who gives alms?

_____

53. Either: (a) Give two results of being unfaithful to God.

(i) _____

(ii) _____

(b) State two ways a Christian can make his faith in God strong.

(i) _____

(ii) _____

Or: (a) Give two results of being unfaithful to Allah.

(i) _____

(ii) _____

(b) State two ways a Moslem can make his faith strong in Allah.

(i) _____

(ii) _____

54. **Either:** (a) Give the importance of the following to Christians.

(i) Baptism:

_____

(ii) Confirmation:

_____

(b) Why are children confirmed in a Christian faith?

_____

(c) What does the Bishop use as a sign of strength during confirmation?

_____

Or: (a) Give the importance of the following to Moslems.

(i) Circumcision:

_____

(ii) fasting:

_____

(b) Why do Moslems get ablution before prayers?

_____

(c) State one material used for getting ablution.

_____

55. **Either**: (a) What is the meaning of the books of Torah?

_____

(b) In which part of the Bible does one find the books of Torah?

_____

(c) Mention any two books of Torah?

(i) _____

(ii) _____

Or: (a) What is the meaning of the word Hadith in Islam?

_____

(b) In which Holy book are Hadith found?

_____

(c) Mention two other books Allah revealed to his people.

(i) _____

(ii) _____